Using Double Numberlines for Ratios

Name:

Use the double numberline to solve the problems.

1) For every 2 cans George collected for recycling he earned 4 cents. After he collected 12 cans, how much money would he have earned?

cans

money

2) A box of candy had 3 cherry pieces for every 10 lemon pieces. If the box had 80 lemon pieces, how many cherry pieces would there be?

lemon

cherry

3) On her MP3 player for every 3 pop song Carol had she also had 9 country song. If she has 15 pop songs on her MP3 player, how many country songs does she have?

pop

country

4) A recipe call for 3 teaspoons of seasoning for every 10 batches of chicken. If you have 90 batches of chicken, how many teaspoons of seasoning will you need?

chicken

easoning

5) A sloppy joe restaurant gave 6 napkins for every 4 items ordered. If someone bought 28 items, how many napkins should they get?

item

napkins

6) The ratio of boys to girls at the park was 10 to 9. If there were 50 boys, how many girls were there?

boys

girls

7) A movie theater put 6 cups of oil for every 4 batches of popcorn they made. After they had made 32 batches of popcorn, how much oil would they have used?

popcorn

oil

8) A builder could get 3 sheets of sheetrock for $5. If he bought 18 sheets, how much money would he have spent?

heetrock

price

Answers

1. _____
2. _____
3. _____
4. _____
5. _____
6. _____
7. _____
8. _____

Using Double Numberlines for Ratios

Name: **Answer Key**

Use the double numberline to solve the problems.

1)

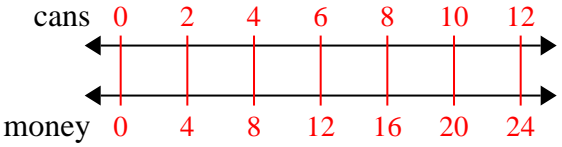

For every 2 cans George collected for recycling he earned 4 cents. After he collected 12 cans, how much money would he have earned?

2)

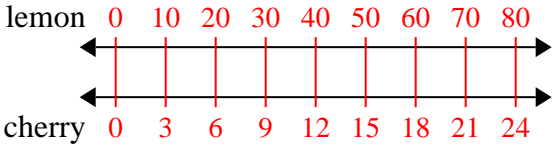

A box of candy had 3 cherry pieces for every 10 lemon pieces. If the box had 80 lemon pieces, how many cherry pieces would there be?

3)

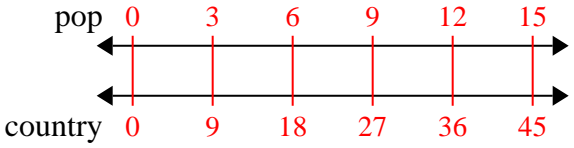

On her MP3 player for every 3 pop song Carol had she also had 9 country song. If she has 15 pop songs on her MP3 player, how many country songs does she have?

4)

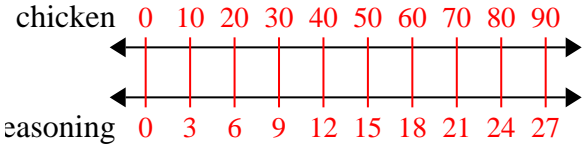

A recipe call for 3 teaspoons of seasoning for every 10 batches of chicken. If you have 90 batches of chicken, how many teaspoons of seasoning will you need?

5)

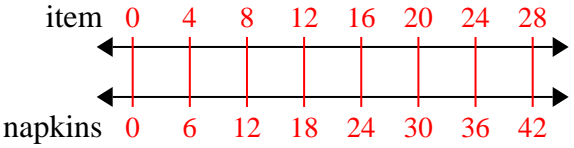

A sloppy joe restaurant gave 6 napkins for every 4 items ordered. If someone bought 28 items, how many napkins should they get?

6)

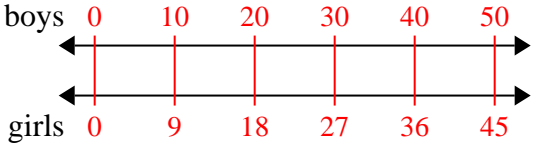

The ratio of boys to girls at the park was 10 to 9. If there were 50 boys, how many girls were there?

7)

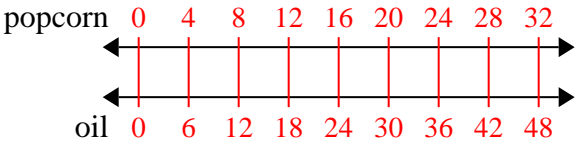

A movie theater put 6 cups of oil for every 4 batches of popcorn they made. After they had made 32 batches of popcorn, how much oil would they have used?

8)

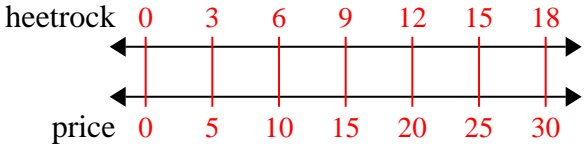

A builder could get 3 sheets of sheetrock for $5. If he bought 18 sheets, how much money would he have spent?

Answers

1. **24**
2. **24**
3. **45**
4. **27**
5. **42**
6. **45**
7. **48**
8. **30**

1-8	88	75	63	50	38	25	13	0